Optical Illusions

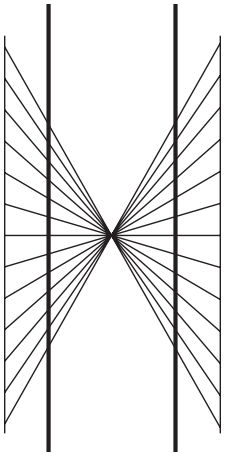

Are the vertical lines parallel?

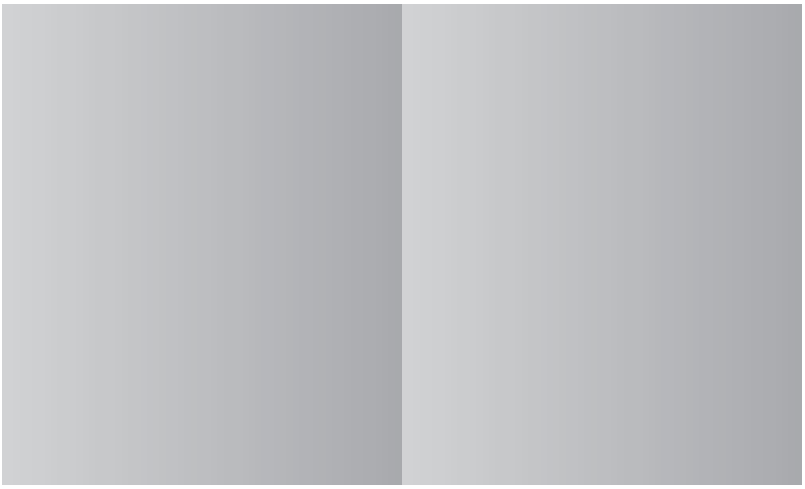

Both rectangles are equally bright. Cover the boundary between them with a pencil and see.

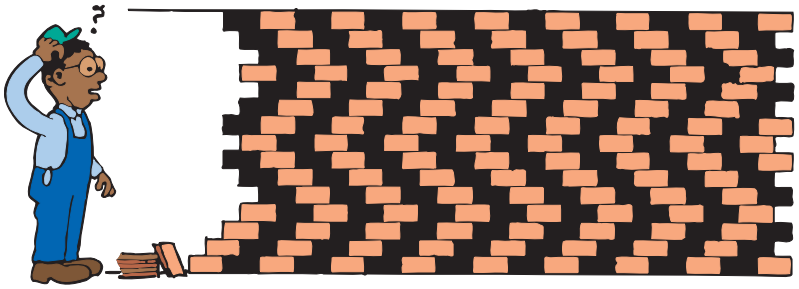

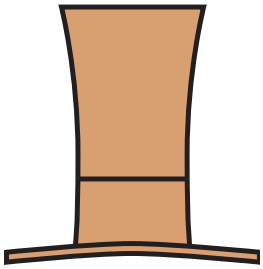

Are the tiles really crooked?

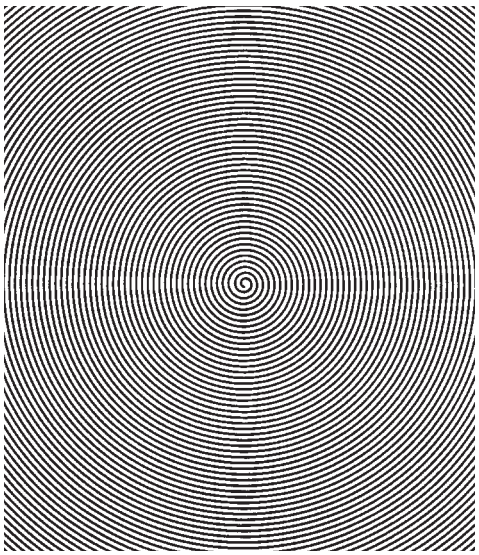

Is the hat taller than the brim is wide?

Do these lines move?

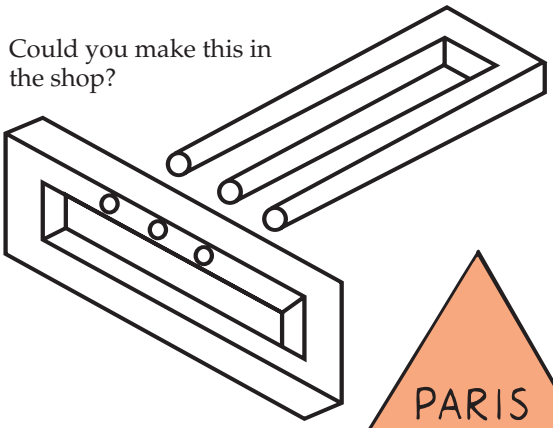

Could you make this in the shop?

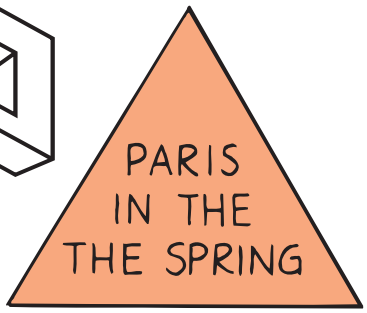

What does this sign read?

© Pearson Education, Inc., or its affiliates. All rights reserved.